Fractions

Name: _____

Colour the shapes to match the fractions.

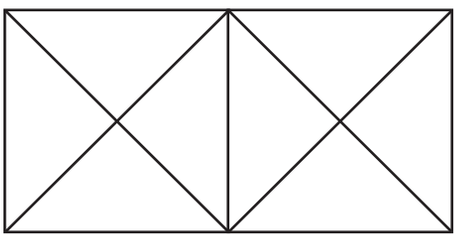

$\frac{3}{8}$

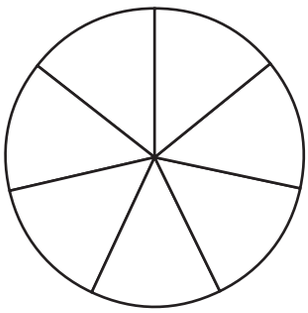

$\frac{5}{7}$

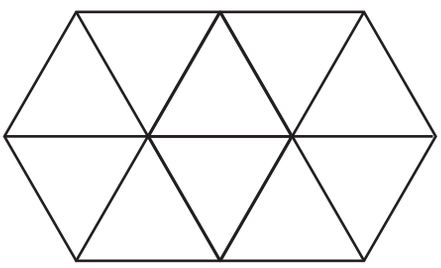

$\frac{5}{10}$

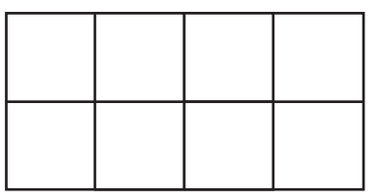

$\frac{4}{8}$

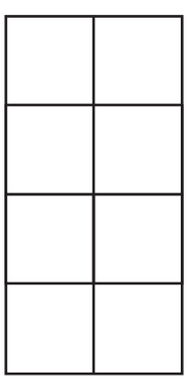

$\frac{5}{8}$

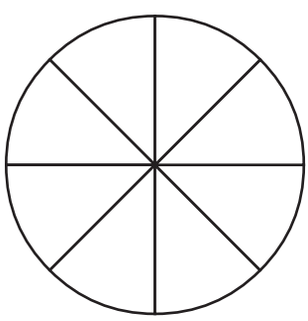

$\frac{7}{8}$

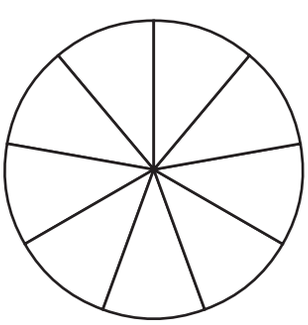

$\frac{4}{9}$

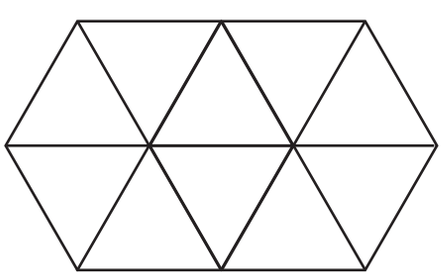

$\frac{3}{10}$